Reading a Pie Graph

Name:

Use the graph to solve.

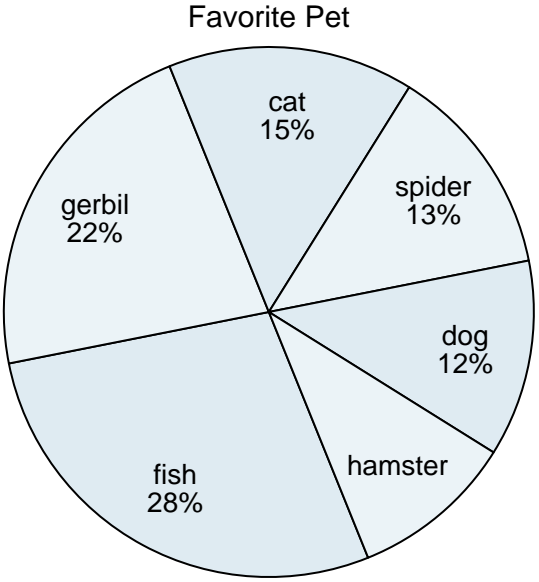

1) Which pet did the greatest number of people like?

2) Which pet did the least amount of people say was their favorite?

3) What percent of people said the hamster was their favorite pet?

4) What percent of people preferred either the cat or the hamster?

5) Which two pets did about half the people say was their favorite?

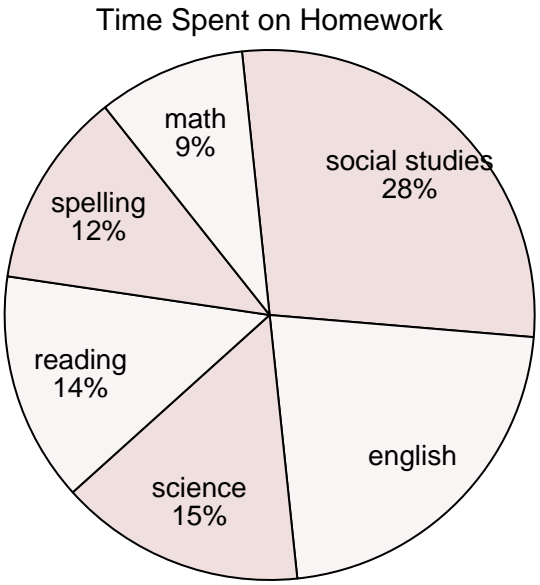

6) The most time was spent on which subject?

7) The least time was spent on which subject?

8) What percent of the time was spent working on english?

9) What is the combined amount of time spent on social studies and reading?

10) Which two subjects accounted for about half the time spent?

Answers

1. _____
2. _____
3. _____
4. _____
5. _____
6. _____
7. _____
8. _____
9. _____
10. _____

1-10	90	80	70	60	50	40	30	20	10	0

Reading a Pie Graph

Name: **Answer Key**

Use the graph to solve.

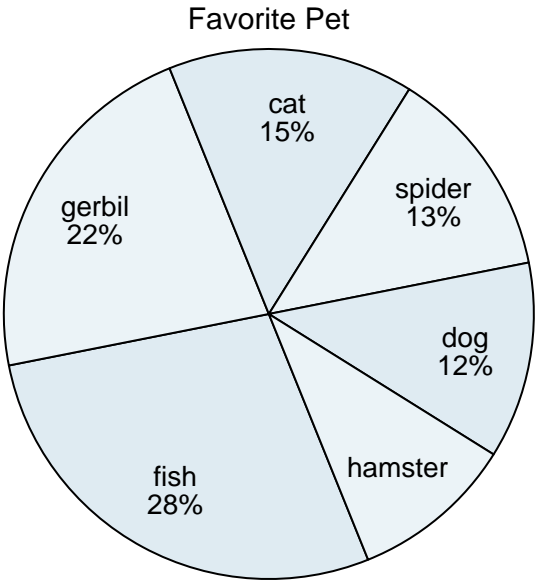

1) Which pet did the greatest number of people like?

2) Which pet did the least amount of people say was their favorite?

3) What percent of people said the hamster was their favorite pet?

4) What percent of people preferred either the cat or the hamster?

5) Which two pets did about half the people say was their favorite?

6)

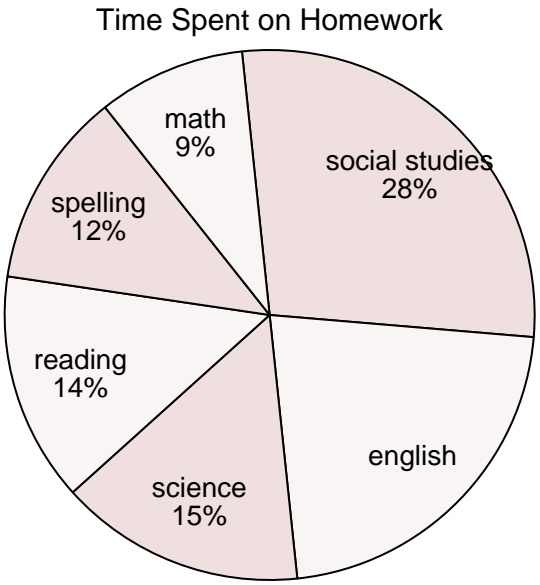

The most time was spent on which subject?

7) The least time was spent on which subject?

8) What percent of the time was spent working on english?

9) What is the combined amount of time spent on social studies and reading?

10) Which two subjects accounted for about half the time spent?

Answers

1. fish
2. hamster
3. 10%
4. 25%
5. fish & gerbil
6. social studies
7. math
8. 22%
9. 42%
10. social studies & english

1-10	90	80	70	60	50	40	30	20	10	0

Use the graph to solve.

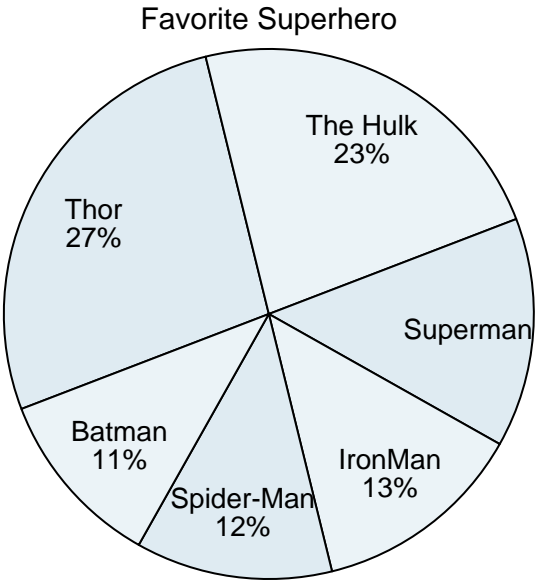

1) Which hero was the most popular?

2) Which hero was the least popular?

3) What percent of people said english was their favorite?

4) What percent of people said either spelling or reading was their favorite?

5) Which two heroes did about half the people say was their favorite?

6)

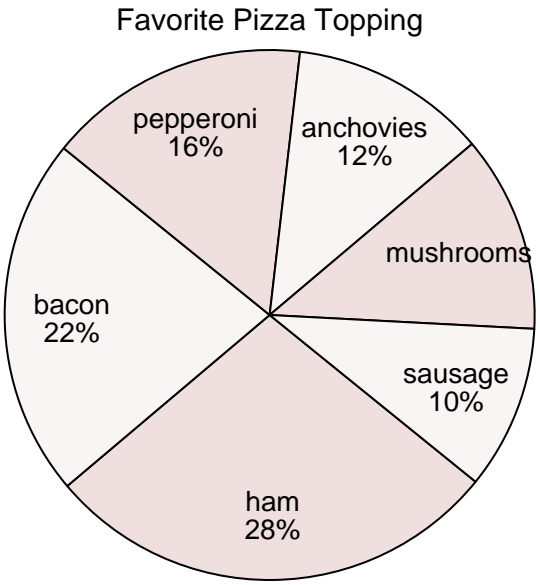

Which topping was the most popular?

7) Which topping was the least popular?

8) What percent of people said mushrooms was their favorite?

9) What percent of people said either ham or pepperoni was their favorite?

10) Which two toppings did about half the people like the best?

Answers

1. _____
2. _____
3. _____
4. _____
5. _____
6. _____
7. _____
8. _____
9. _____
10. _____

1-10	90	80	70	60	50	40	30	20	10	0

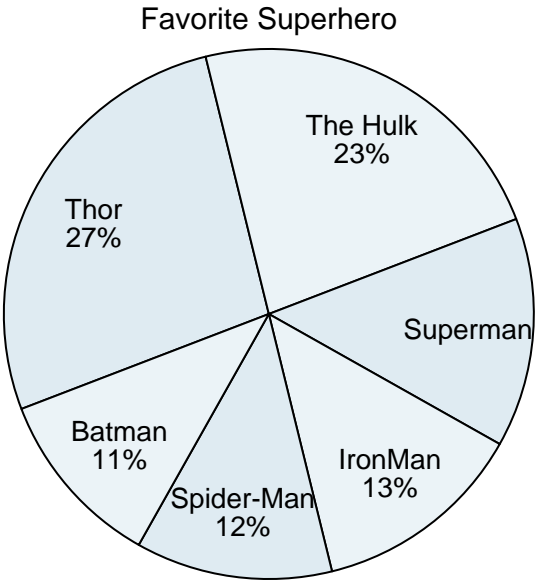

Use the graph to solve.

1) Which hero was the most popular?

2) Which hero was the least popular?

3) What percent of people said english was their favorite?

4) What percent of people said either spelling or reading was their favorite?

5) Which two heroes did about half the people say was their favorite?

6) Which topping was the most popular?

7) Which topping was the least popular?

8) What percent of people said mushrooms was their favorite?

9) What percent of people said either ham or pepperoni was their favorite?

10)

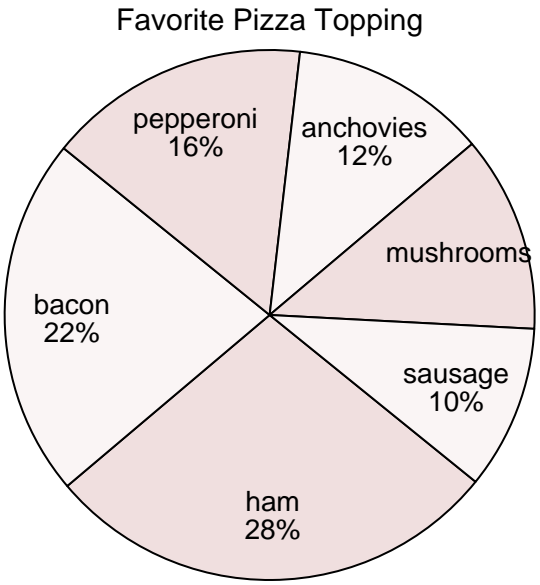

Which two toppings did about half the people like the best?

Answers

1. social studies
2. reading
3. 22%
4. 26%
5. social studies & Thor
6. ham
7. sausage
8. 12%
9. 44%
10. ham & bacon

1-10	90	80	70	60	50	40	30	20	10	0

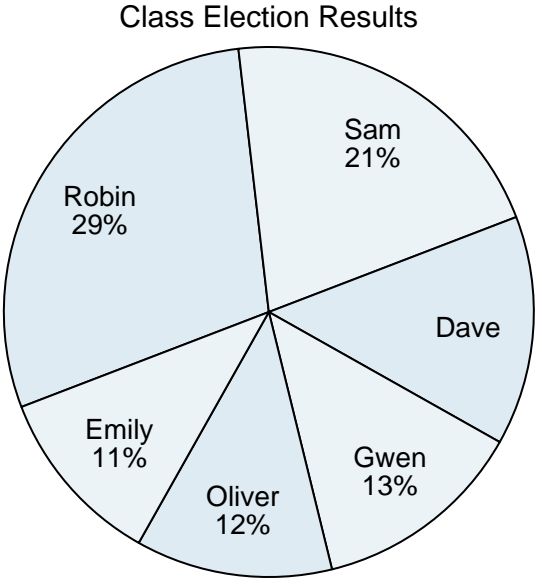

Use the graph to solve.

1) Who won the election?

2) Who got the least number of votes?

3) What percent of people voted for mushrooms?

4) What percent of people voted for either ham or pepperoni?

5) Which two candidates had about half the votes?

6) Which topping was the most popular?

7) Which topping was the least popular?

8) What percent of people said ham was their favorite?

9) What percent of people said either ham or mushrooms was their favorite?

10)

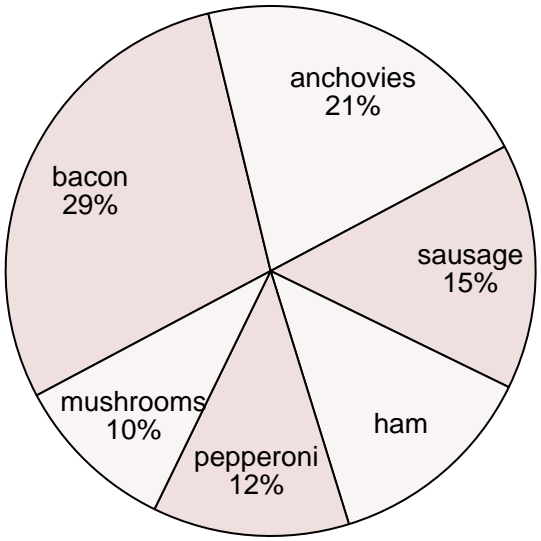

Which two toppings did about half the people like the best?

Answers

1. _____
2. _____
3. _____
4. _____
5. _____
6. _____
7. _____
8. _____
9. _____
10. _____

1-10	90	80	70	60	50	40	30	20	10	0

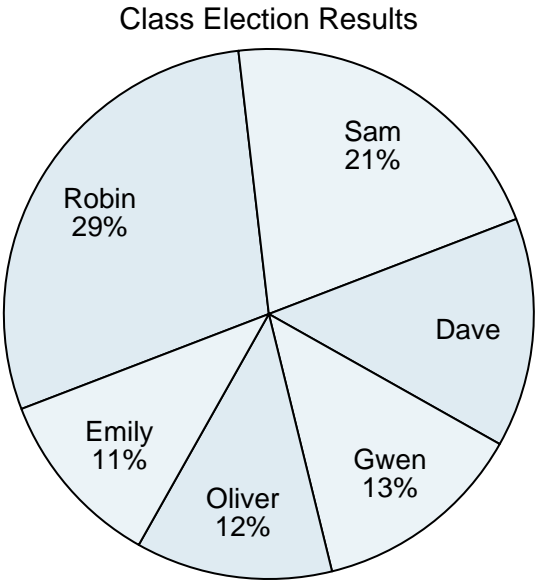

Use the graph to solve.

1) Who won the election?

2) Who got the least number of votes?

3) What percent of people voted for mushrooms?

4) What percent of people voted for either ham or pepperoni?

5) Which two candidates had about half the votes?

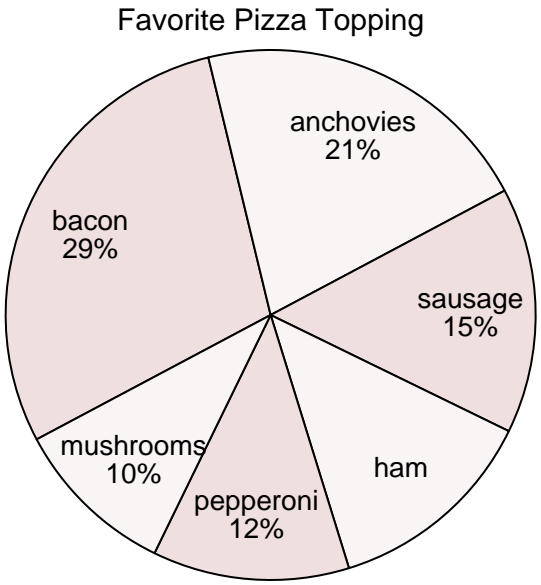

6) Which topping was the most popular?

7) Which topping was the least popular?

8) What percent of people said ham was their favorite?

9) What percent of people said either ham or mushrooms was their favorite?

10) Which two toppings did about half the people like the best?

Answers

1. Robin
2. Dave
3. 12%
4. 44%
5. Robin & ham
6. bacon
7. mushrooms
8. 13%
9. 23%
10. bacon & anchovies

1-10	90	80	70	60	50	40	30	20	10	0

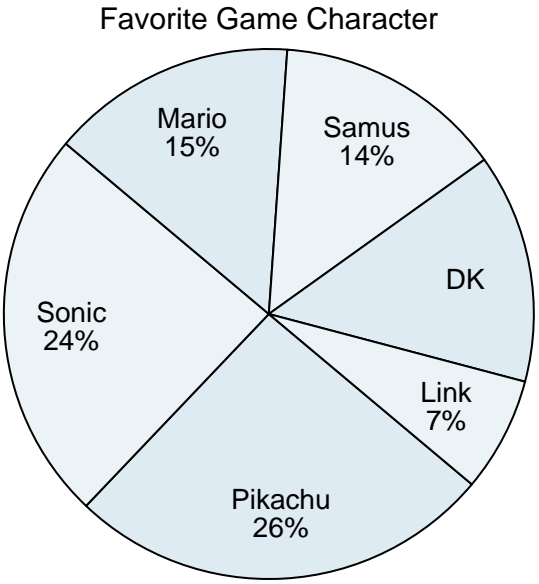

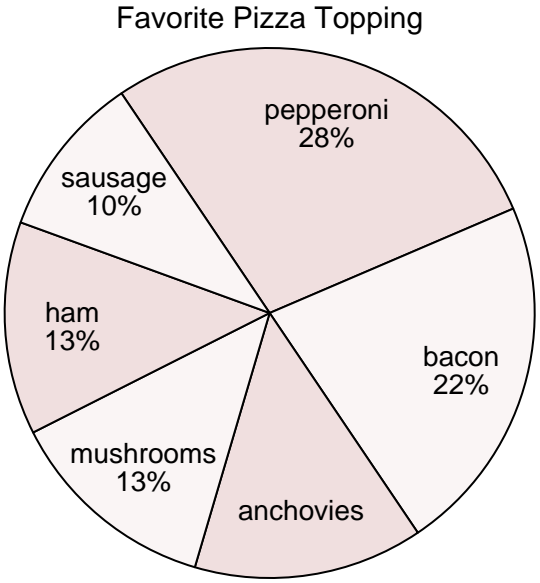

Use the graph to solve.

1) Which character was the most popular?

2) Which character was the least popular?

3) What percent of people said ham was their favorite?

4) What percent of people said either mushrooms or anchovies was their favorite?

5) Which two characters did about half the people say was their favorite?

6) Which topping was the most popular?

7) Which topping was the least popular?

8) What percent of people said anchovies was their favorite?

9) What percent of people said either mushrooms or ham was their favorite?

10) Which two toppings did about half the people like the best?

Answers

1. _____
2. _____
3. _____
4. _____
5. _____
6. _____
7. _____
8. _____
9. _____
10. _____

1-10	90	80	70	60	50	40	30	20	10	0

Reading a Pie Graph

Name: **Answer Key**

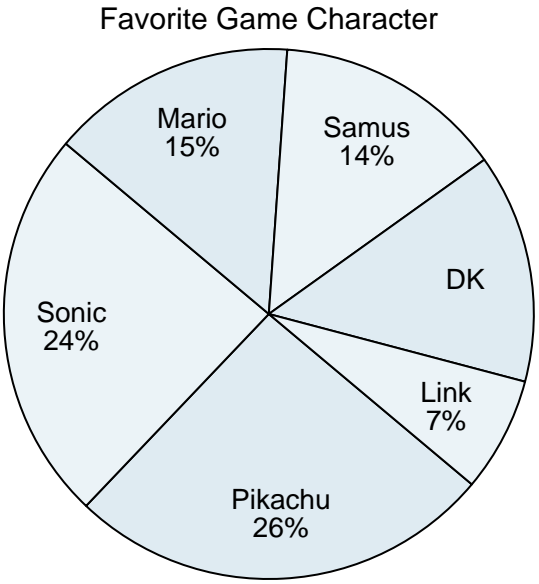

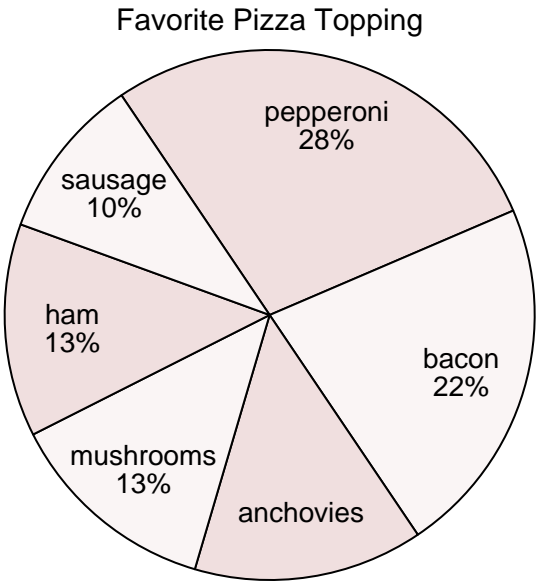

Use the graph to solve.

1) Which character was the most popular?

2) Which character was the least popular?

3) What percent of people said ham was their favorite?

4) What percent of people said either mushrooms or anchovies was their favorite?

5) Which two characters did about half the people say was their favorite?

6) Which topping was the most popular?

7) Which topping was the least popular?

8) What percent of people said anchovies was their favorite?

9) What percent of people said either mushrooms or ham was their favorite?

10) Which two toppings did about half the people like the best?

Answers

1. **bacon**
2. **Mario**
3. **13%**
4. **31%**
5. **bacon & Pikachu**
6. **pepperoni**
7. **sausage**
8. **14%**
9. **26%**
10. **pepperoni & bacon**

1-10	90	80	70	60	50	40	30	20	10	0

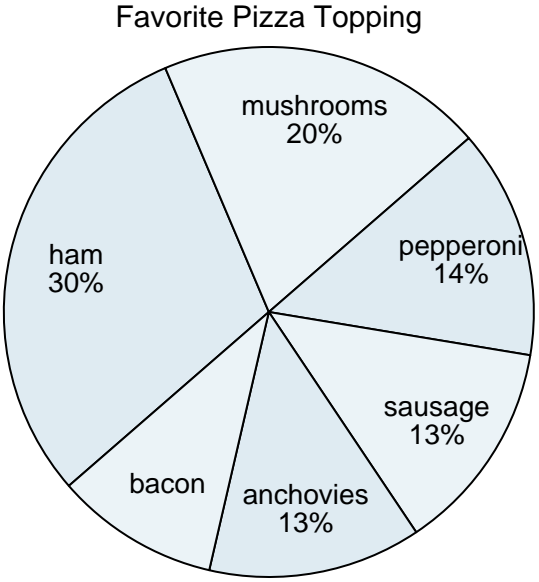

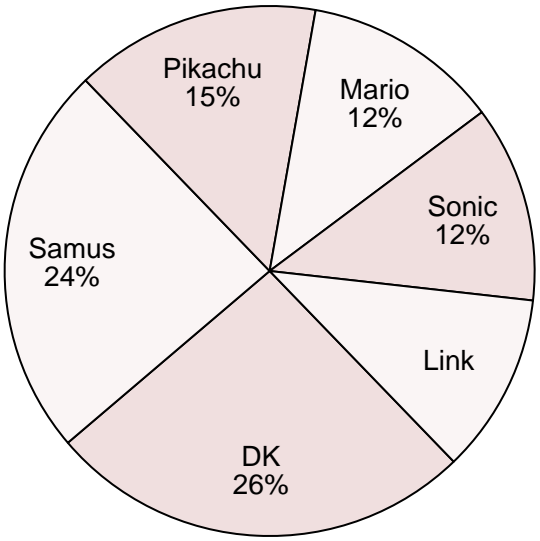

Use the graph to solve.

1) Which topping was the most popular?

2) Which topping was the least popular?

3) What percent of people said anchovies was their favorite?

4) What percent of people said either ham or bacon was their favorite?

5) Which two toppings did about half the people like the best?

6) Which character was the most popular?

7) Which character was the least popular?

8) What percent of people said Link was their favorite?

9) What percent of people said either Pikachu or Mario was their favorite?

10) Which two characters did about half the people say was their favorite?

Answers

1. _____
2. _____
3. _____
4. _____
5. _____
6. _____
7. _____
8. _____
9. _____
10. _____

1-10	90	80	70	60	50	40	30	20	10	0

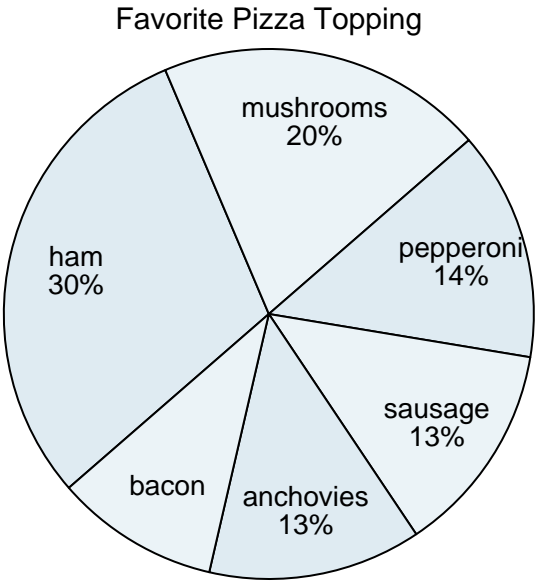

Use the graph to solve.

1) Which topping was the most popular?

2) Which topping was the least popular?

3) What percent of people said anchovies was their favorite?

4) What percent of people said either ham or bacon was their favorite?

5) Which two toppings did about half the people like the best?

6) Which character was the most popular?

7) Which character was the least popular?

8) What percent of people said Link was their favorite?

9) What percent of people said either Pikachu or Mario was their favorite?

10)

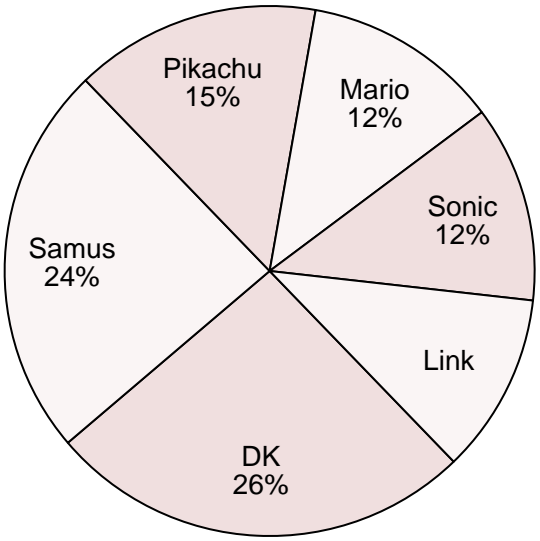

Which two characters did about half the people say was their favorite?

Answers

1. **ham**
2. **bacon**
3. **13%**
4. **40%**
5. **ham & mushrooms**
6. **DK**
7. **Link**
8. **11%**
9. **27%**
10. **DK & Samus**

1-10	90	80	70	60	50	40	30	20	10	0

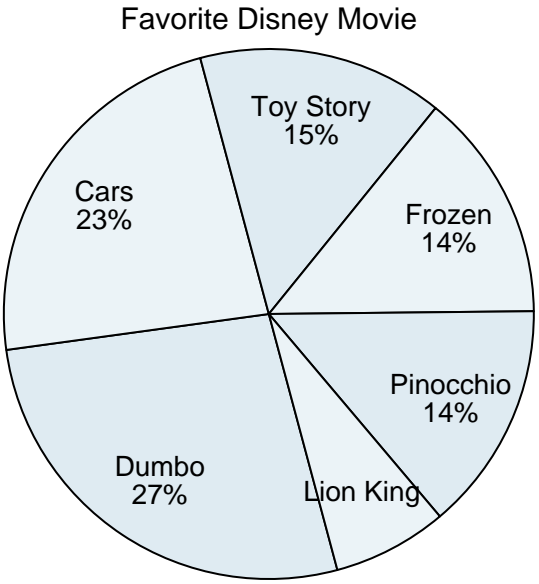

Use the graph to solve.

1) Which movie was the most popular?

2) Which movie was the least popular?

3) What percent of people said Link was their favorite?

4) What percent of people said either Sonic or Samus was their favorite?

5) Which two movies did about half the people say was their favorite?

6) Which hero was the most popular?

7) Which hero was the least popular?

8) What percent of people said The Hulk was their favorite?

9) What percent of people said either Superman or Batman was their favorite?

10)

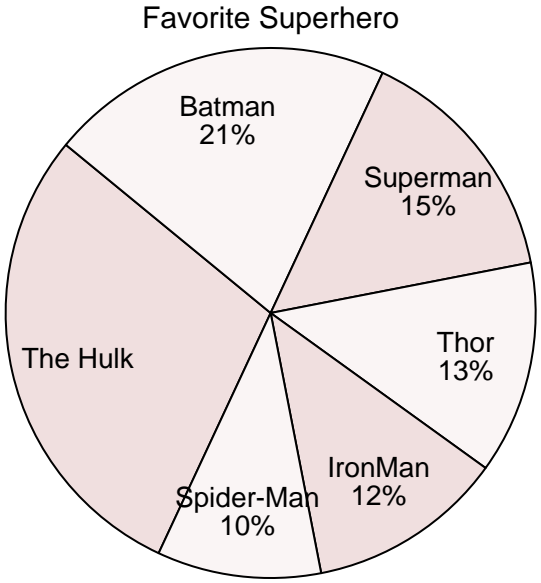

Which two heroes did about half the people say was their favorite?

Answers

1. _____
2. _____
3. _____
4. _____
5. _____
6. _____
7. _____
8. _____
9. _____
10. _____

1-10	90	80	70	60	50	40	30	20	10	0

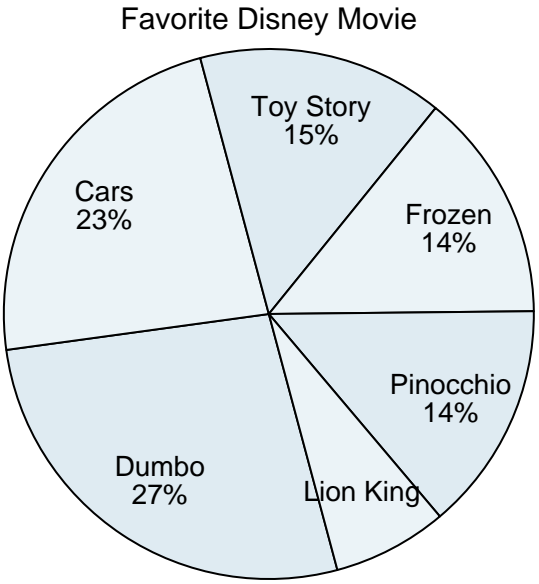

Use the graph to solve.

1) Which movie was the most popular?

2) Which movie was the least popular?

3) What percent of people said Link was their favorite?

4) What percent of people said either Sonic or Samus was their favorite?

5) Which two movies did about half the people say was their favorite?

6) Which hero was the most popular?

7) Which hero was the least popular?

8) What percent of people said The Hulk was their favorite?

9) What percent of people said either Superman or Batman was their favorite?

10)

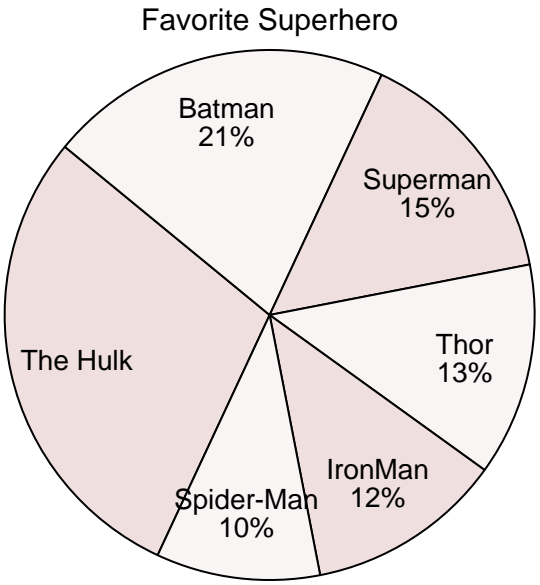

Which two heroes did about half the people say was their favorite?

Answers

1. **Dumbo**
2. **Toy Story**
3. **11%**
4. **36%**
5. **Dumbo & DK**
6. **The Hulk**
7. **Spider-Man**
8. **29%**
9. **36%**
10. **The Hulk & Batman**

1-10	90	80	70	60	50	40	30	20	10	0

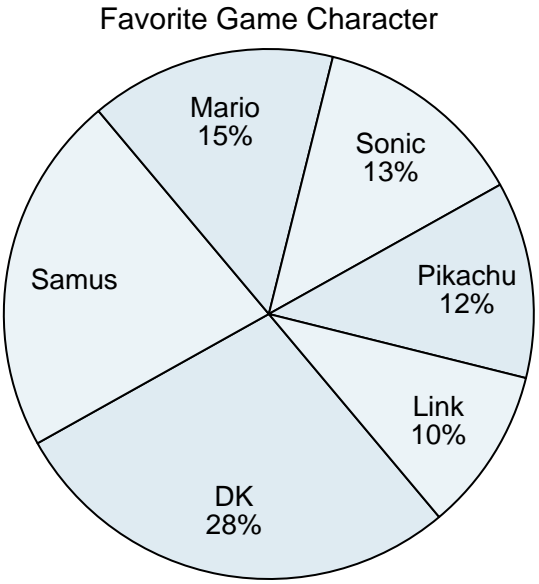

Use the graph to solve.

1)

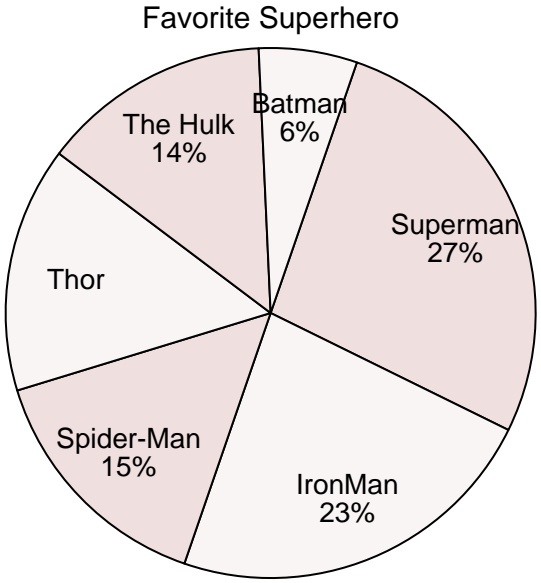

Which character was the most popular?

2) Which character was the least popular?

3) What percent of people said The Hulk was their favorite?

4) What percent of people said either The Hulk or Batman was their favorite?

5) Which two characters did about half the people say was their favorite?

6) Which hero was the most popular?

7) Which hero was the least popular?

8) What percent of people said Thor was their favorite?

9) What percent of people said either Superman or IronMan was their favorite?

10) Which two heroes did about half the people say was their favorite?

Answers

1. _____
2. _____
3. _____
4. _____
5. _____
6. _____
7. _____
8. _____
9. _____
10. _____

1-10	90	80	70	60	50	40	30	20	10	0

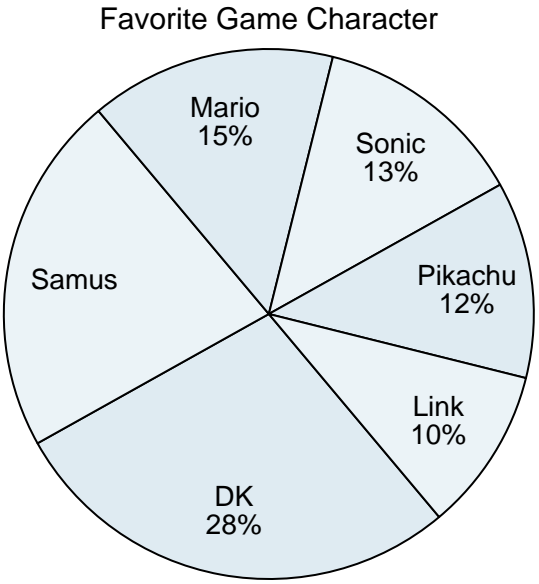

Use the graph to solve.

1)

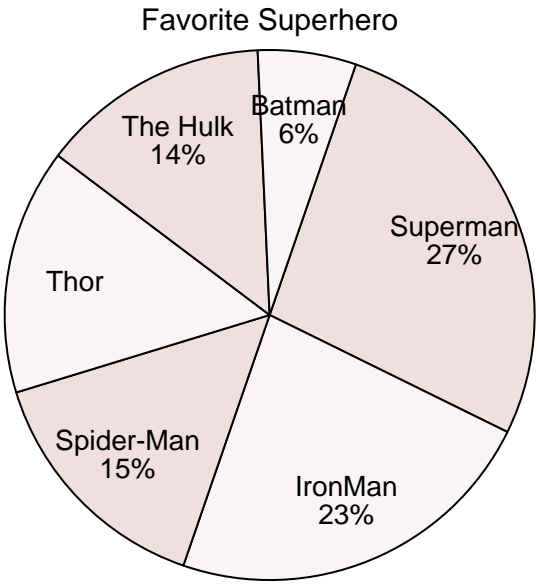

Which character was the most popular?

2) Which character was the least popular?

3) What percent of people said The Hulk was their favorite?

4) What percent of people said either The Hulk or Batman was their favorite?

5) Which two characters did about half the people say was their favorite?

6) Which hero was the most popular?

7) Which hero was the least popular?

8) What percent of people said Thor was their favorite?

9) What percent of people said either Superman or IronMan was their favorite?

10) Which two heroes did about half the people say was their favorite?

Answers

1. The Hulk
2. Mario
3. 29%
4. 50%
5. The Hulk & DK
6. Superman
7. Batman
8. 15%
9. 50%
10. Superman & IronMan

1-10	90	80	70	60	50	40	30	20	10	0

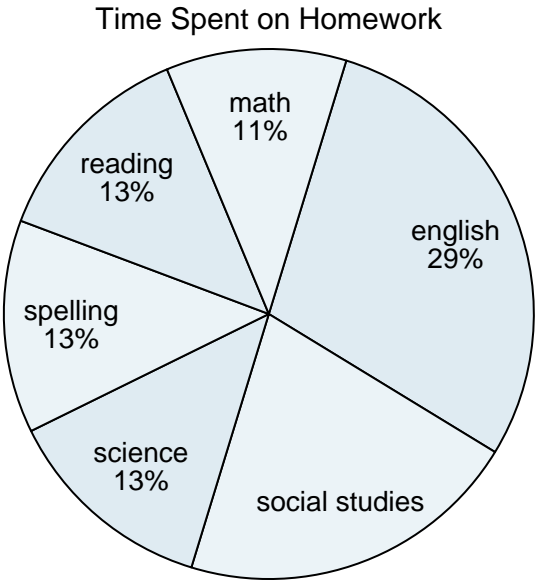

Use the graph to solve.

1)

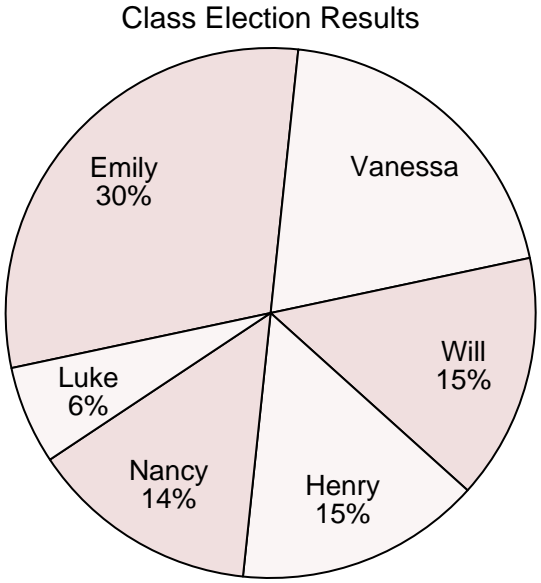

The most time was spent on which subject?

2) The least time was spent on which subject?

3) What percent of the time was spent working on Thor?

4) What is the combined amount of time spent on IronMan and Spider-Man?

5) Which two subjects accounted for about half the time spent?

6) Who won the election?

7) Who got the least number of votes?

8) What percent of people voted for Vanessa?

9) What percent of people voted for either Vanessa or Luke?

10) Which two candidates had about half the votes?

Answers

1. _____
2. _____
3. _____
4. _____
5. _____
6. _____
7. _____
8. _____
9. _____
10. _____

1-10	90	80	70	60	50	40	30	20	10	0

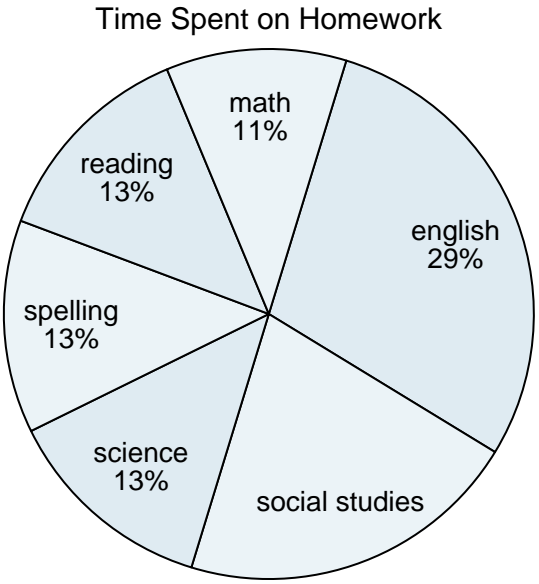

Use the graph to solve.

1) The most time was spent on which subject?

2) The least time was spent on which subject?

3) What percent of the time was spent working on Thor?

4) What is the combined amount of time spent on IronMan and Spider-Man?

5) Which two subjects accounted for about half the time spent?

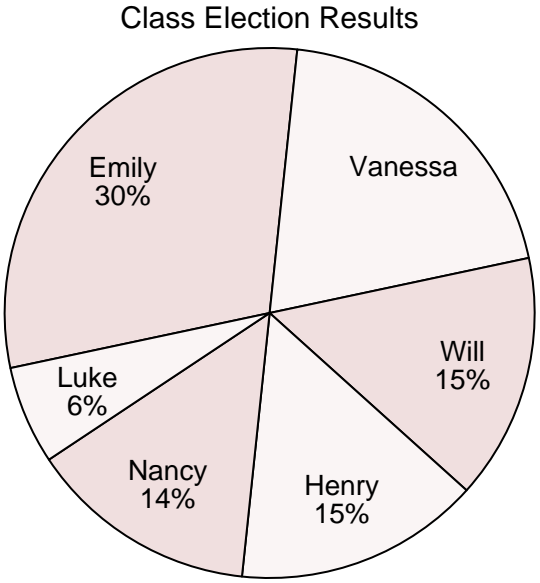

6) Who won the election?

7) Who got the least number of votes?

8) What percent of people voted for Vanessa?

9) What percent of people voted for either Vanessa or Luke?

10) Which two candidates had about half the votes?

Answers

1. **english**
2. **Thor**
3. **15%**
4. **38%**
5. **english & Superman**
6. **Emily**
7. **Luke**
8. **20%**
9. **26%**
10. **Emily & Vanessa**

1-10	90	80	70	60	50	40	30	20	10	0

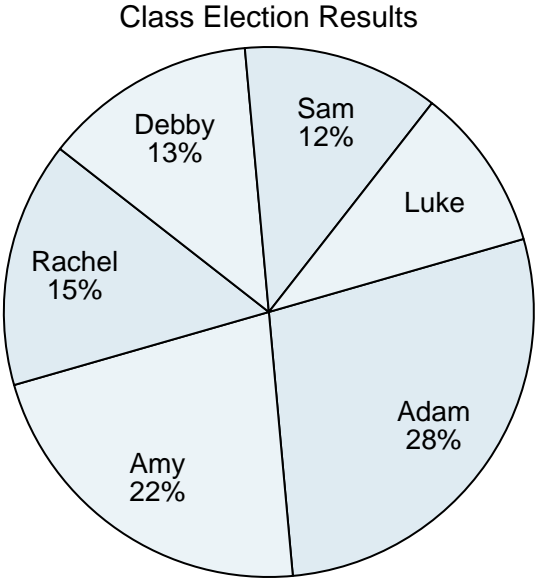

Use the graph to solve.

1) Who won the election?

2) Who got the least number of votes?

3) What percent of people voted for Vanessa?

4) What percent of people voted for either Henry or Luke?

5) Which two candidates had about half the votes?

6) Which character was the most popular?

7) Which character was the least popular?

8) What percent of people said Samus was their favorite?

9) What percent of people said either Link or Sonic was their favorite?

10) Which two characters did about half the people say was their favorite?

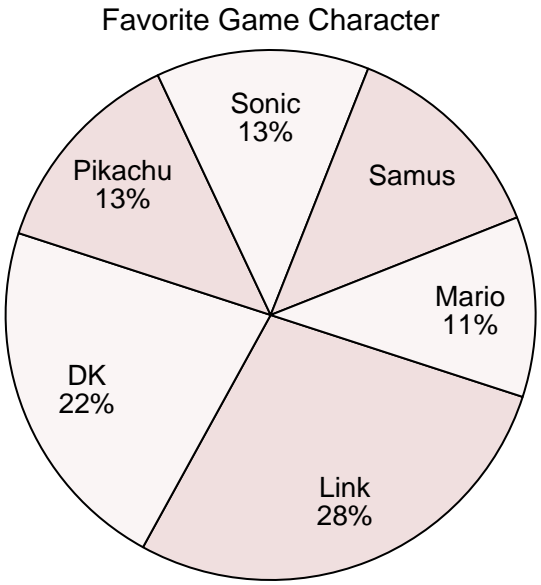

Answers

1. _____
2. _____
3. _____
4. _____
5. _____
6. _____
7. _____
8. _____
9. _____
10. _____

1-10	90	80	70	60	50	40	30	20	10	0

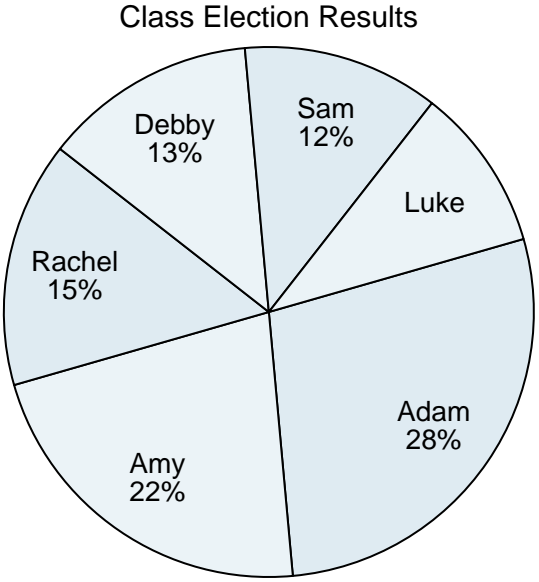

Use the graph to solve.

1) Who won the election?

2) Who got the least number of votes?

3) What percent of people voted for Vanessa?

4) What percent of people voted for either Henry or Luke?

5) Which two candidates had about half the votes?

6) Which character was the most popular?

7) Which character was the least popular?

8) What percent of people said Samus was their favorite?

9) What percent of people said either Link or Sonic was their favorite?

10) Which two characters did about half the people say was their favorite?

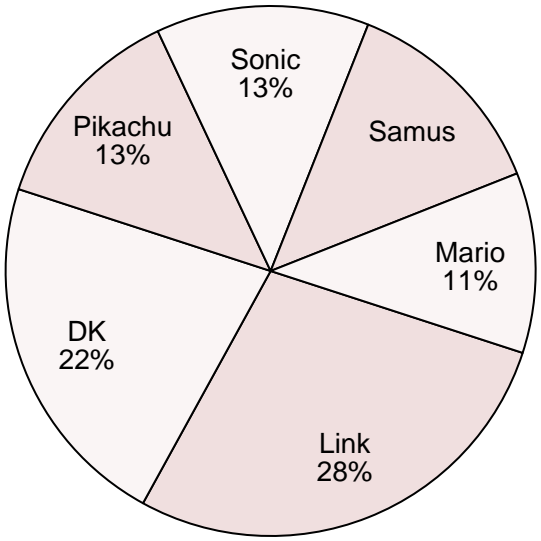

Answers

1. **Emily**
2. **Henry**
3. **20%**
4. **25%**
5. **Emily & Adam**
6. **Link**
7. **Mario**
8. **13%**
9. **41%**
10. **Link & DK**

1-10	90	80	70	60	50	40	30	20	10	0

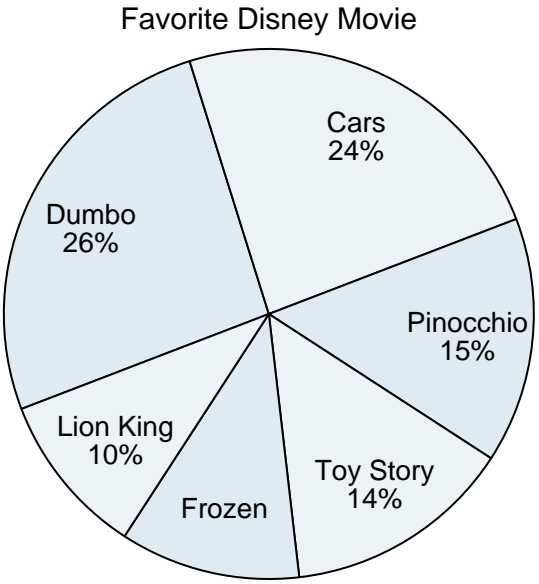

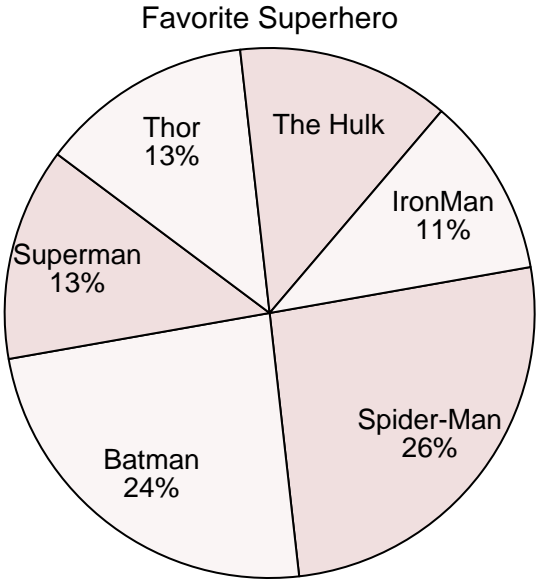

Use the graph to solve.

1) Which movie was the most popular?

2) Which movie was the least popular?

3) What percent of people said Samus was their favorite?

4) What percent of people said either DK or Samus was their favorite?

5) Which two movies did about half the people say was their favorite?

6) Which hero was the most popular?

7) Which hero was the least popular?

8) What percent of people said The Hulk was their favorite?

9) What percent of people said either Thor or Superman was their favorite?

10) Which two heroes did about half the people say was their favorite?

Answers

1. _____
2. _____
3. _____
4. _____
5. _____
6. _____
7. _____
8. _____
9. _____
10. _____

1-10	90	80	70	60	50	40	30	20	10	0

Reading a Pie Graph

Name: **Answer Key**

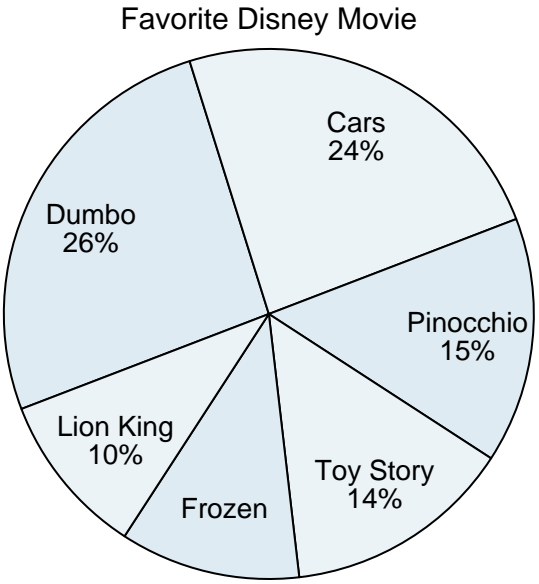

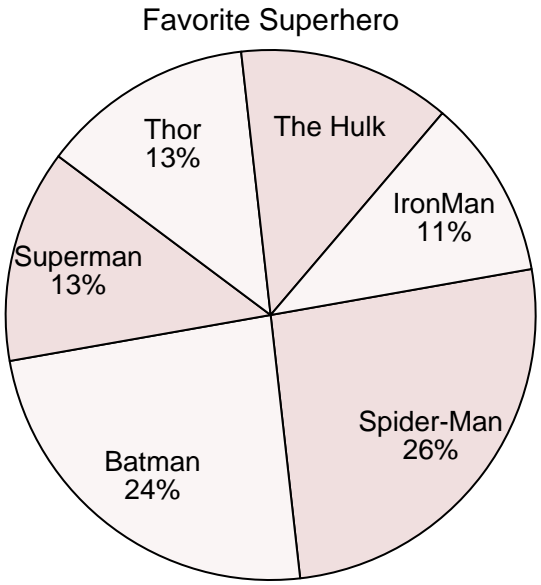

Use the graph to solve.

1) Which movie was the most popular?

2) Which movie was the least popular?

3) What percent of people said Samus was their favorite?

4) What percent of people said either DK or Samus was their favorite?

5) Which two movies did about half the people say was their favorite?

6) Which hero was the most popular?

7) Which hero was the least popular?

8) What percent of people said The Hulk was their favorite?

9) What percent of people said either Thor or Superman was their favorite?

10) Which two heroes did about half the people say was their favorite?

Answers

1. **Link**
2. **Toy Story**
3. **13%**
4. **35%**
5. **Link & Dumbo**
6. **Spider-Man**
7. **IronMan**
8. **13%**
9. **26%**
10. **Spider-Man & Batman**

1-10	90	80	70	60	50	40	30	20	10	0